Today's agenda:

Electromagnetic Waves.

Energy Carried by Electromagnetic Waves.

Momentum and Radiation Pressure of an Electromagnetic Wave.

Maxwell's Equations

Recall:

$$\oint \vec{E} \cdot d\vec{A} = \frac{q_{enclosed}}{\varepsilon_o}$$

$$\oint \vec{B} \cdot d\vec{A} = 0$$

$$\oint \vec{E} \cdot d\vec{s} = -\frac{d\Phi_B}{dt}$$

$$\oint \vec{B} \cdot d\vec{s} = \mu_0 I_{encl} + \mu_0 \varepsilon_0 \frac{d\Phi_E}{dt}$$

These four equations provide a complete description of electromagnetism.

Maxwell's equations can also be written in differential form:

$$\vec{\nabla} \cdot \vec{E} = \frac{\rho}{\varepsilon_0}$$

$$\vec{\nabla} \cdot \vec{B} = 0$$

$$\vec{\nabla} \times \vec{E} = -\frac{d\vec{B}}{dt}$$

$$\vec{\nabla} \times \vec{B} = \frac{1}{c^2}\frac{d\vec{E}}{dt} + \mu_0 \vec{J}$$

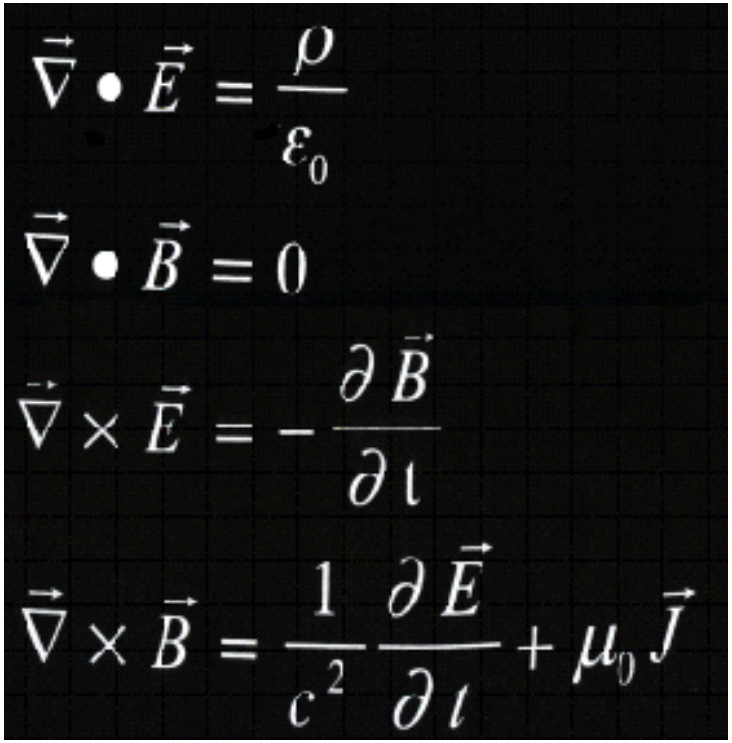

Missouri S&T Society of Physics Students T-Shirt!

Maxwell's Equations

$$\oint \vec{E} \cdot d\vec{A} = \frac{q_{enclosed}}{\varepsilon_o}$$

$$\oint \vec{B} \cdot d\vec{A} = 0$$

$$\oint \vec{E} \cdot d\vec{s} = -\frac{d\Phi_B}{dt}$$

$$\oint \vec{B} \cdot d\vec{s} = \mu_0 I_{encl} + \mu_0 \varepsilon_0 \frac{d\Phi_E}{dt}$$

- oscillating electric and magnetic fields can **"sustain each other"** away from source charges and fields

Faraday's law $\frac{d}{dt} B \rightarrow E$

Ampere's law $\frac{d}{dt} E \rightarrow B$

- result: electromagnetic waves that propagates through space

- electromagnetic waves always involve both $\vec{E}$ and $\vec{B}$ fields

- propagation direction, $\vec{E}$ field and $\vec{B}$ field form **right-handed triple** of vectors

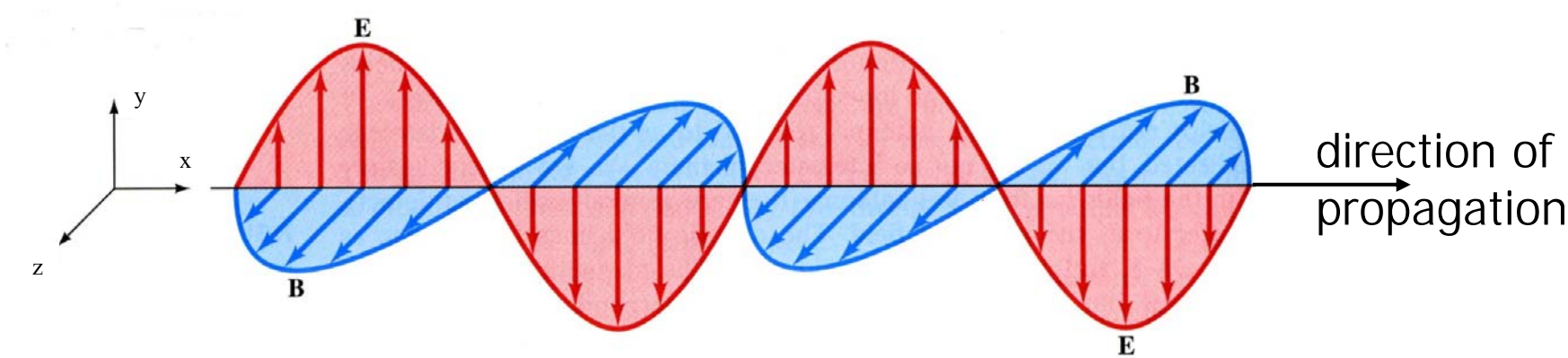

Example:

wave propagating in x-direction
$\vec{E}$ field in y-direction
$\vec{B}$ field in z-direction
values of E and B depend only upon x and t

Wave equation

- combine Faraday's law and Ampere's law
- for wave traveling in x-direction with $\vec{E}$ in y-direction and $\vec{B}$ in z direction:

Wave equation:

$$\frac{\partial^2 E_y}{\partial x^2} = \mu_0 \varepsilon_0 \frac{\partial^2 E_y(x,t)}{\partial t^2} \qquad \frac{\partial^2 B_z}{\partial x^2} = \mu_0 \varepsilon_0 \frac{\partial^2 B_z(x,t)}{\partial t^2}$$

- E and B are not independent: $\frac{\partial E_y}{\partial x} = -\frac{\partial B_z}{\partial t}$

Solutions of the wave equation

$$E_y = E_{max}\sin(kx - \omega t)$$

$$B_z = B_{max}\sin(kx - \omega t)$$

E_{max} and B_{max} are the electric and magnetic field amplitudes

Wave number k, wave length λ

$$k = \frac{2\pi}{\lambda}$$

Angular frequency ω, frequency f

$$\omega = 2\pi f$$

Wave speed

$$f\lambda = \frac{\omega}{k} = c$$

$$c = \frac{1}{\sqrt{\mu_0 \varepsilon_0}}$$

$$\frac{\partial E_y}{\partial x} = -\frac{\partial B_z}{\partial t}$$

$$\frac{\partial\left[E_{max}\sin(kx - \omega t)\right]}{\partial x} = -\frac{\partial\left[B_{max}\sin(kx - \omega t)\right]}{\partial t}$$

$$E_{max}\ k\ \cos(kx - \omega t) = B_{max}\ \omega\cos(kx - \omega t)$$

$$\boxed{\frac{E_{max}}{B_{max}} = \frac{E}{B} = \frac{\omega}{k} = c = \frac{1}{\sqrt{\mu_0\varepsilon_0}}.}$$

Ratio of electric field magnitude to magnetic field magnitude in an electromagnetic wave equals the speed of light.

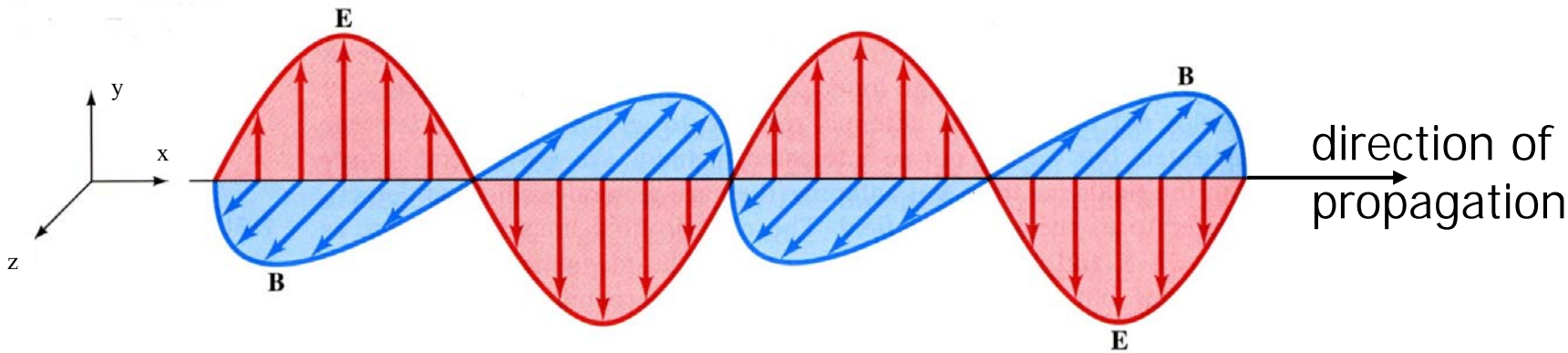

This static image doesn't show how the wave propagates.

Here are animations, available on-line:

http://phet.colorado.edu/en/simulation/radio-waves
(shows electric field only)

http://www.phy.ntnu.edu.tw/ntnujava/index.php?topic=35

Here is a movie.

Types of electromagnetic waves

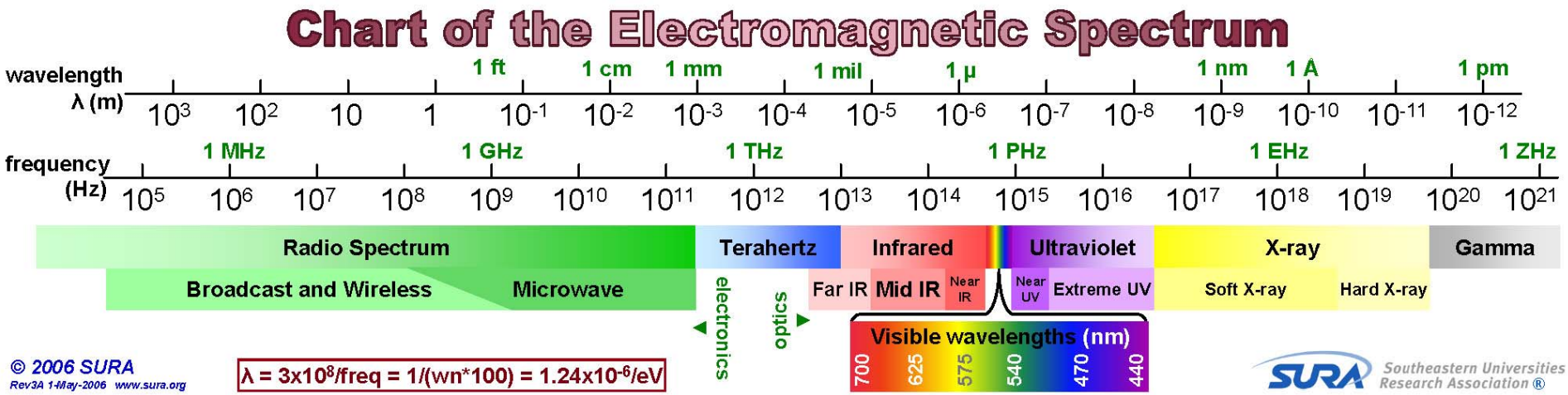

- enormous range of wave lengths and frequencies
- spans more than 15 orders of magnitude

Applications of electromagnetic waves

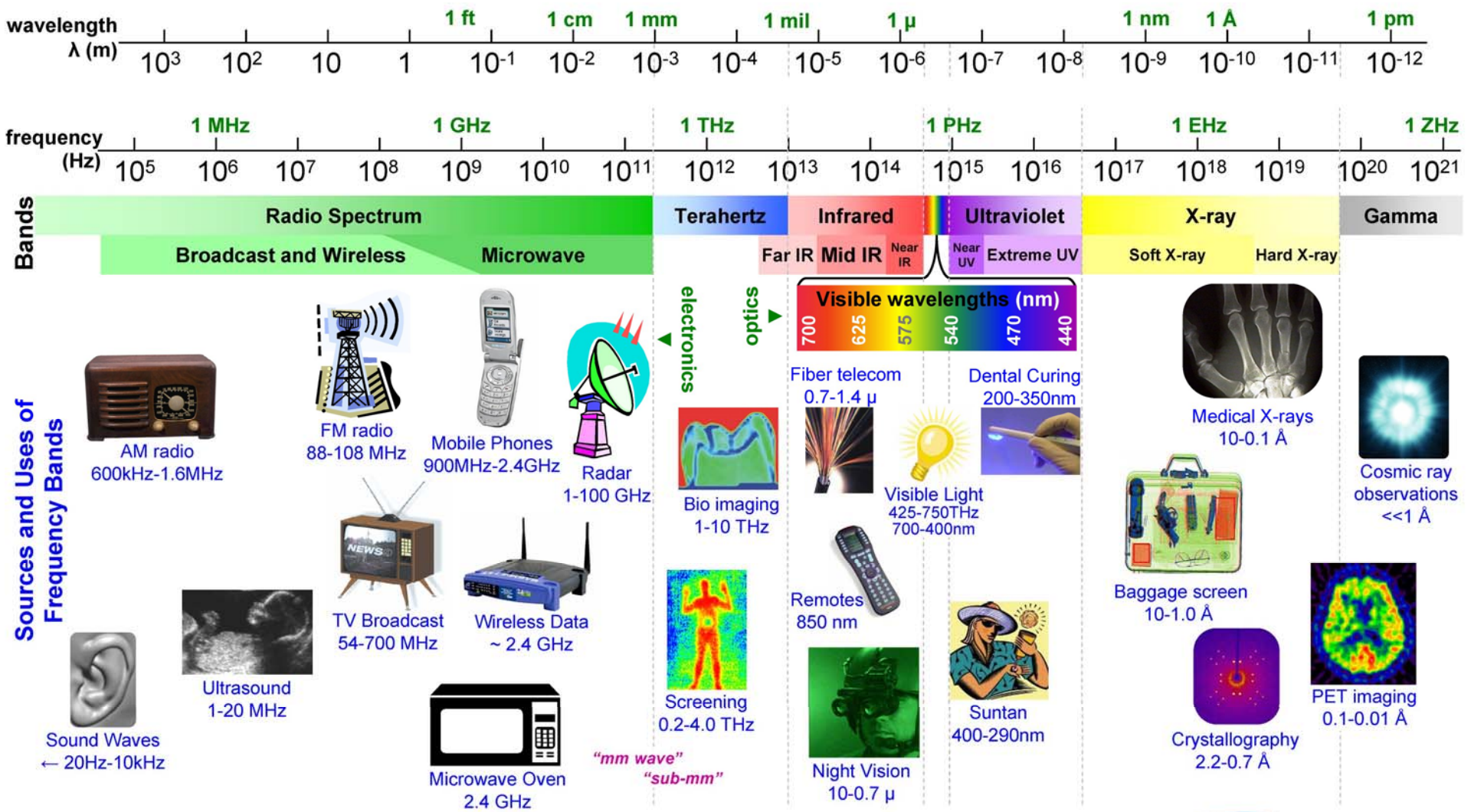

$\lambda = 3\times10^8/\text{freq} = 1/(\text{wn}*100) = 1.24\times10^{-6}/\text{eV}$

© 2006 SURA www.sura.org
Copyrighted images used with permission. Rev3A 1-May-2006

SURA Southeastern Universities Research Association ®

Today's agenda:

Electromagnetic Waves.

Energy Carried by Electromagnetic Waves.

Momentum and Radiation Pressure of an Electromagnetic Wave.

Energy Carried by Electromagnetic Waves

rate of energy flow:

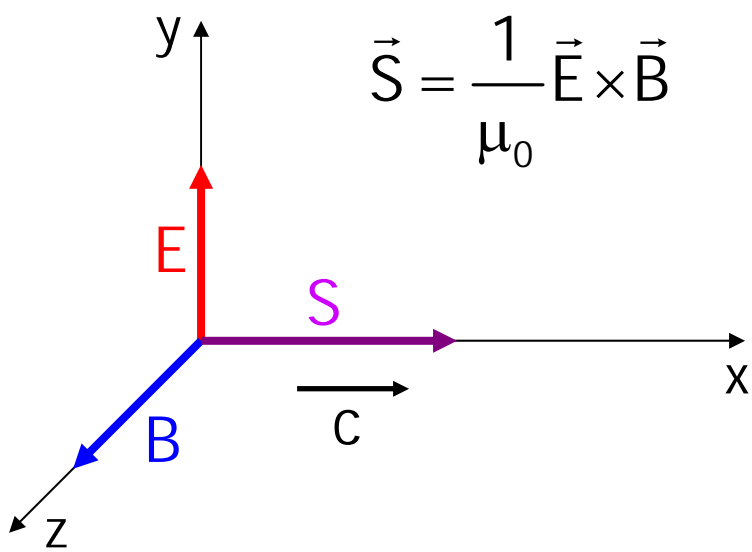

- **Poynting vector*** $\vec{S}$

*J. H. Poynting, 1884.

$$\vec{S} = \frac{1}{\mu_0}\vec{E}\times\vec{B}$$

This is derived from Maxwell's equations.

- $\vec{S}$ represents **energy current density**, i.e., energy per time per area or **power per area** (units $J/(s\cdot m^2) = W/m^2$)

- direction of $\vec{S}$ is along the direction of wave propagation

$$\vec{S} = \frac{1}{\mu_0}\vec{E}\times\vec{B}$$

for EM wave: $\left|\vec{E}\times\vec{B}\right| = EB$

so $S = \dfrac{EB}{\mu_0}$.

because $B = E/c$

$$S = \frac{E^2}{\mu_0 c} = \frac{cB^2}{\mu_0}.$$

These equations for S apply at any instant of time and represent the instantaneous rate at which energy is passing through a unit area.

$$S = \frac{EB}{\mu_0} = \frac{E^2}{\mu_0 c} = \frac{cB^2}{\mu_0}$$

EM waves are sinusoidal. $E_y = E_{max}\sin(kx - \omega t)$

$B_z = B_{max}\sin(kx - \omega t)$

EM wave propagating along x-direction

The **average of S** over one or more cycles is called the **wave intensity I**.

The time average of $\sin^2(kx - \omega t)$ is ½, so

$$I = S_{average} = \langle S \rangle = \frac{E_{max}B_{max}}{2\mu_0} = \frac{E_{max}^2}{2\mu_0 c} = \frac{cB_{max}^2}{2\mu_0}$$

Notice the 2's in this equation.

This equation is the same as 32-29 in your text, using $c = 1/(\mu_0\varepsilon_0)^{1/2}$.

Energy Density

- so far: energy transported by EM wave
- now: **energy stored in the field** in some volume of space

energy densities (energy per volume)

$$u_E = \frac{1}{2}\varepsilon_0 E^2 \qquad u_B = \frac{1}{2}\frac{B^2}{\mu_0}$$

Using $B = E/c$ and $c = 1/(\mu_0\varepsilon_0)^{1/2}$:

$$u_B = \frac{1}{2}\frac{B^2}{\mu_0} = \frac{1}{2}\frac{\left(E/c\right)^2}{\mu_0} = \frac{1}{2}\frac{\mu_0\varepsilon_0 E^2}{\mu_0} = \frac{1}{2}\varepsilon_0 E^2$$

$$\boxed{u_B = u_E = \frac{1}{2}\varepsilon_0 E^2 = \frac{1}{2}\frac{B^2}{\mu_0}}$$

remember: E and B are sinusoidal functions of time

total energy density:

$$u = u_B + u_E = \varepsilon_0 E^2 = \frac{B^2}{\mu_0}$$

instantaneous energy densities
(E and B vary with time)

- average over one or more cycles of electromagnetic wave gives factor ½ from average of $\sin^2(kx - \omega t)$.

$$\langle u_E \rangle = \frac{1}{4}\varepsilon_0 E_{max}^2 \ , \ \langle u_B \rangle = \frac{1}{4}\frac{B_{max}^2}{\mu_0}, \ \text{and} \ \boxed{\langle u \rangle = \frac{1}{2}\varepsilon_0 E_{max}^2 = \frac{1}{2}\frac{B_{max}^2}{\mu_0}}$$

Recall: intensity of an EM wave

$$S_{average} = \langle S \rangle = \frac{1}{2}\frac{E_{max}^2}{\mu_0 c} = \frac{1}{2}\frac{cB_{max}^2}{\mu_0} = c\langle u \rangle$$

Help!

E or B individually:

At time t: $$u_B(t) = u_E(t) = \frac{1}{2}\varepsilon_0 E^2(t) = \frac{1}{2}\frac{B^2(t)}{\mu_0}$$

Average: $$\langle u_E \rangle = \frac{1}{4}\varepsilon_0 E_{max}^2 \qquad \langle u_B \rangle = \frac{1}{4}\frac{B_{max}^2}{\mu_0},$$

Total:

At time t: $$u(t) = \varepsilon_0 E^2(t) = \frac{B^2(t)}{\mu_0}$$

Average: $$\langle u \rangle = \frac{1}{2}\varepsilon_0 E_{max}^2 = \frac{1}{2}\frac{B_{max}^2}{\mu_0}$$

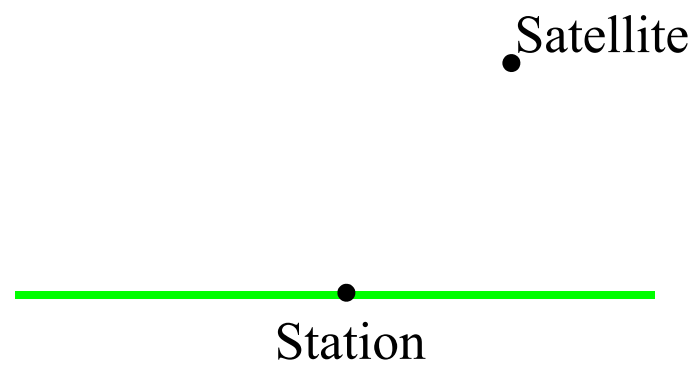

Example: a radio station on the surface of the earth radiates a sinusoidal wave with an average total power of 50 kW.* Assuming the wave is radiated equally in all directions above the ground, find the amplitude of the electric and magnetic fields detected by a satellite 100 km from the antenna.

Strategy: we want E_{max}, B_{max}. We are given average power.

From the average power we can calculate intensity, and from intensity we can calculate E_{max} and B_{max}.

*In problems like this you need to ask whether the power is radiated into all space or into just part of space.

Example: a radio station on the surface of the earth radiates a sinusoidal wave with an average total power of 50 kW.* Assuming the wave is radiated equally in all directions above the ground, find the amplitude of the electric and magnetic fields detected by a satellite 100 km from the antenna.

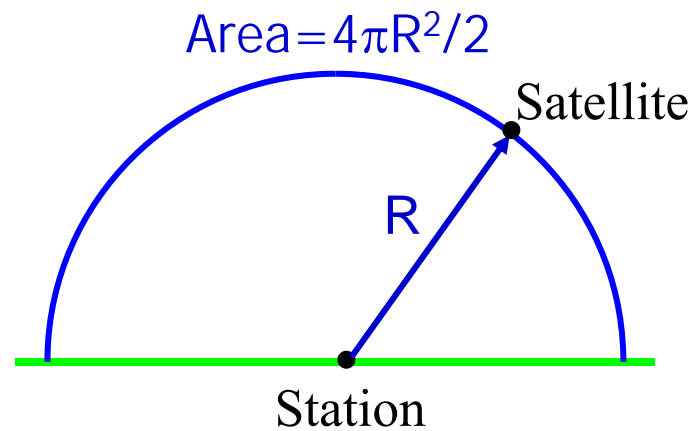

All the radiated power passes through the **hemispherical surface*** so the average power per unit area (the intensity) is

$$I = \left(\frac{\text{power}}{\text{area}}\right)_{\text{average}} = \frac{P}{2\pi R^2} = \frac{\left(5.00\times10^4\ \text{W}\right)}{2\pi\left(1.00\times10^5\ \text{m}\right)^2} = 7.96\times10^{-7}\ \text{W/m}^2$$

Today's lecture is brought to you by the letter P.

*In problems like this you need to ask whether the power is radiated into all space or into just part of space.

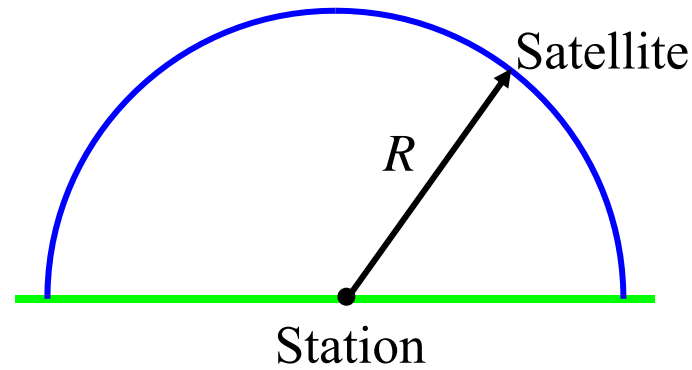

$$I = \langle S \rangle = \frac{1}{2}\frac{E_{max}^2}{\mu_0 c}$$

$$E_{max} = \sqrt{2\mu_0 c I}$$

$$= \sqrt{2\left(4\pi\times10^{-7}\right)\left(3\times10^{8}\right)\left(7.96\times10^{-7}\right)}\ \mathrm{V/m}$$

$$= 2.45\times10^{-2}\ \mathrm{V/m}$$

$$B_{max} = \frac{E_{max}}{c} = \frac{\left(2.45\times10^{-2}\ \mathrm{V/m}\right)}{\left(3\times10^{8}\ \mathrm{m/s}\right)} = 8.17\times10^{-11}\ \mathrm{T}$$

You could get Bmax from $I = c\, B_{max}^2/2\mu_0$, but that's a lot more work

Example: for the radio station in the previous example, calculate the average energy densities associated with the electric and magnetic field at the location of the satelite.

$$\langle u_E \rangle = \frac{1}{4}\varepsilon_0 E_{max}^2$$

$$\langle u_B \rangle = \frac{1}{4}\frac{B_{max}^2}{\mu_0}$$

$$\langle u_E \rangle = \frac{1}{4}\left(8.85\times10^{-12}\right)\left(2.45\times10^{-2}\right)^2 \frac{J}{m^3}$$

$$\langle u_B \rangle = \frac{1}{4}\frac{\left(8.17\times10^{-11}\right)^2}{\left(4\pi\times10^{-7}\right)}\frac{J}{m^3}$$

$$\langle u_E \rangle = 1.33\times10^{-15}\frac{J}{m^3}$$

$$\langle u_B \rangle = 1.33\times10^{-15}\frac{J}{m^3}$$

If you are smart, you will write $\langle u_B \rangle = \langle u_E \rangle = 1.33\text{x}10^{-15}$ J/m^3 and be done with it.

Today's agenda:

Electromagnetic Waves.

Energy Carried by Electromagnetic Waves.

Momentum and Radiation Pressure of an Electromagnetic Wave.

Momentum of electromagnetic wave

- EM waves carry linear momentum as well as energy

momentum stored in wave in some volume of space

- momentum density (momentum per volume):

$$\frac{d\langle p\rangle}{dV} = \frac{\langle S\rangle}{c^2} = \frac{I}{c^2}$$

dp is momentum carried in volume dV

momentum transported by EM wave:

- momentum current density (momentum per area and time)

$$c\frac{d\langle p\rangle}{dV} = \frac{\langle S\rangle}{c} = \frac{I}{c}$$

Radiation Pressure

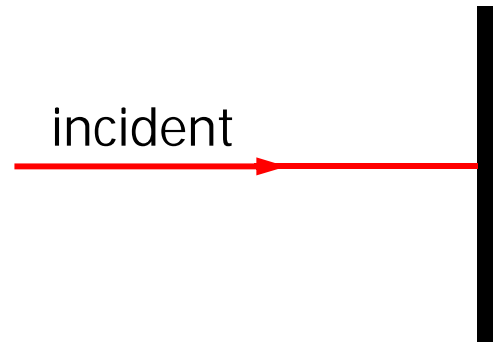

- if EM radiation is incident on an object for a time dt and if radiation is entirely **absorbed**:

object gains momentum

$$d\langle p\rangle = \frac{\langle S\rangle}{c} A\, dt$$

- Newton's 2nd Law (F = dp/dt): **force** $\langle F\rangle = \frac{\langle S\rangle}{c} A$

- Radiation exerts **pressure** $\boxed{\langle P_{rad}\rangle = \frac{\langle F\rangle}{A} = \frac{\langle S\rangle}{c} = \frac{I}{c}}$

(for total **absorption**)

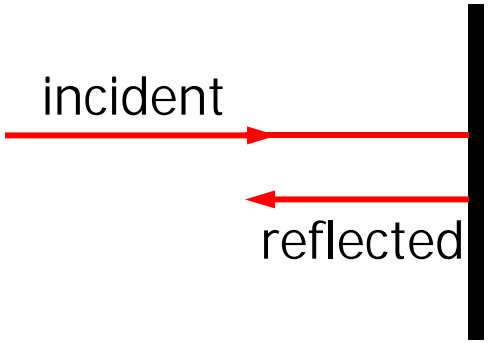

- if radiation is totally **reflected** by object, then magnitude of momentum change of the object is **twice** that for total absorption.

$$d\langle p\rangle = 2\frac{\langle S\rangle}{c} A\, dt$$

- Newton's 2nd Law (F = dp/dt): **force** $\langle F\rangle = 2\frac{\langle S\rangle}{c} A$

- Radiation exerts **pressure** $\boxed{\langle P_{rad}\rangle = \frac{\langle F\rangle}{A} = 2\frac{\langle S\rangle}{c} = 2\frac{I}{c}}$

(for total **reflection**)

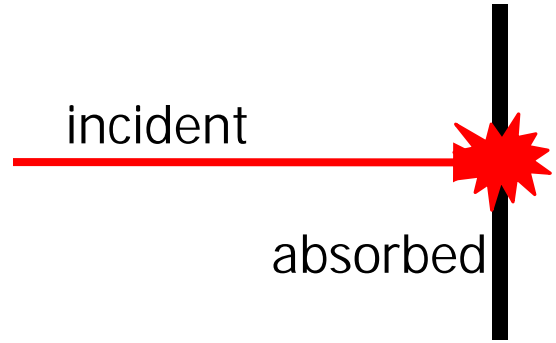

$$\langle P_{rad} \rangle = \frac{I}{c}$$ (total absorption)

Using the arguments above it can also be shown that:

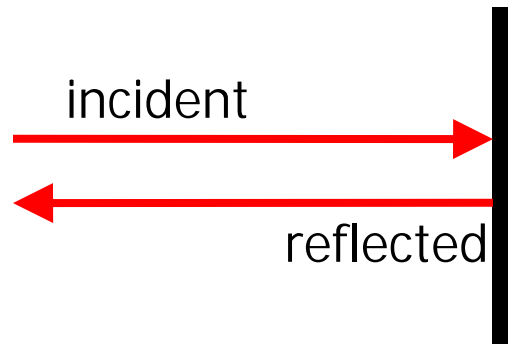

$$\langle P_{rad} \rangle = \frac{2I}{c}$$ (total reflection)

If an electromagnetic wave does not strike a surface, it still carries momentum away from its emitter, and exerts $P_{rad}=I/c$ on the emitter.

Example: a satellite orbiting the earth has solar energy collection panels with a total area of 4.0 m^2. If the sun's radiation is incident perpendicular to the panels and is completely absorbed, find the average solar power absorbed and the average force associated with the radiation pressure. The intensity (I or $S_{average}$) of sunlight prior to passing through the earth's atmosphere is 1.4 kW/m^2.

$$\text{Power} = IA = \left(1.4\times10^{3}\ \mathrm{W/m^2}\right)\left(4.0\ \mathrm{m^2}\right) = 5.6\times10^{3}\,\mathrm{W} = 5.6\ \mathrm{kW}$$

Assuming total absorption of the radiation:

$$P_{rad} = \frac{S_{average}}{c} = \frac{I}{c} = \frac{\left(1.4\times10^{3}\ \mathrm{W/m^2}\right)}{\left(3\times10^{8}\ \mathrm{m/s}\right)} = 4.7\times10^{-6}\,\mathrm{Pa}$$

$$F = P_{rad}A = \left(4.7\times10^{-6}\ \mathrm{N/m^2}\right)\left(4.0\ \mathrm{m^2}\right) = 1.9\times10^{-5}\,\mathrm{N}$$

Caution! The letter P (or p) has been used in this lecture for power, pressure, and momentum!

Light Mill (Crookes radiometer)

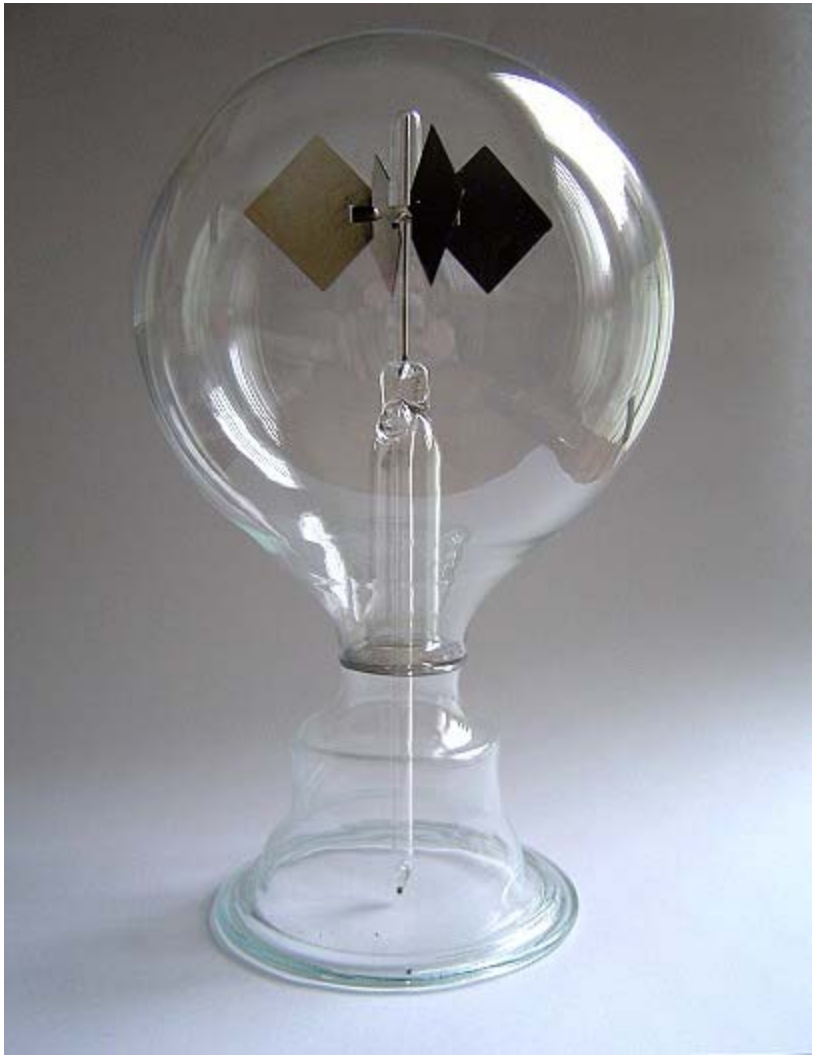

- airtight glass bulb, containing a partial vacuum
- vanes mounted on a spindle (one side black, one silver)
- vanes rotate when exposed to light

This is **NOT** caused by radiation pressure!!

(if vacuum is too good, mill does not turn)

Mill is heat engine: black surface heats up, detailed mechanism leading to motion is complicated, research papers are written about this!

New starting equations from this lecture:

$$\vec{S} = \frac{1}{\mu_0}\vec{E}\times\vec{B}$$

$$S_{average} = \frac{1}{2}\frac{E_{max}^2}{\mu_0 c} = \frac{1}{2}\frac{cB_{max}^2}{\mu_0}$$

$$\frac{E_{max}}{B_{max}} = \frac{E}{B} = c = \frac{1}{\sqrt{\varepsilon_0\mu_0}}$$

$$u_B = u_E = \frac{1}{2}\varepsilon_0 E^2 = \frac{1}{2}\frac{B^2}{\mu_0}$$

$$k = \frac{2\pi}{\lambda},\ \ \omega = 2\pi f,\ \ f\lambda = \frac{\omega}{k} = c$$

$$\langle u\rangle = \frac{1}{2}\varepsilon_0 E_{max}^2 = \frac{1}{2}\frac{B_{max}^2}{\mu_0}$$

$$|\Delta p| = \frac{\Delta U}{c}\ \text{ or }\ \frac{2\Delta U}{c}$$

$$P_{rad} = \frac{I}{c}\ \text{ or }\ \frac{2I}{c}$$

There are even more on your starting equation sheet; they are derived from the above!